W2.02

Single-step Vector Worksheet

10-7-2004

I. For the first six problems, draw the indicated vector and show the components into which it is resolved. Calculate (after estimating) all answers.

1. A person walks 200 meters at 27° degrees North of East

2. A car moves 60 m/s at an angle of 35° degrees West of South

3. A magnet attracts a steel ball with a force of 220 newtons at 25° North of West

4. A rocket accelerates at 45 m/s^2 at 65 degrees South of East

5. A cannonball is launched with a speed of 170 m/s at 40° above the horizontal

6. The momentum of an ocean liner is 3.75×10^9 N-s at 30° North of East

II. *For the next six problems, you are given two components of a vector. Calculate (after estimating) and draw the resultant of the vectors. Include direction.*

1. A man walks 45 meters East, then 23 meters South. What is his displacement?

2. A small plane is seen moving at 90 m/s East while drifting North at a speed of 30 m/s due to high winds. What is its overall velocity?

3. Jane pushes a box with 60 Newtons due West, while Jim pulls the same box due South with a force of 42 Newtons. What is the total force on the box?

4. A rocket accelerates horizontally at 25 m/s^2 while at the same time gravity accelerates the rocket downward at 10 m/s^2. What is the total acceleration of the rocket?

5. A car's momentum is 20,000 N-s North, and a truck's momentum is 30,000 N-s West. If their momenta were combined (if they collided, for example) what would the total be?

6. A boat sails North at 10.4 m/s (relative to the water) while a current carries it due East at 6.7 m/s. What is its velocity relative to an observer fixed on the dock?

W2.02

Single-step Vector Worksheet – Key

10-7-2004

III. For the first six problems, draw the indicated vector and show the components into which it is resolved. Calculate (after estimating) all answers.

1.

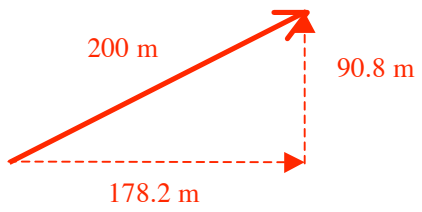

A person walks 200 meters at 27° degrees North of East

2.

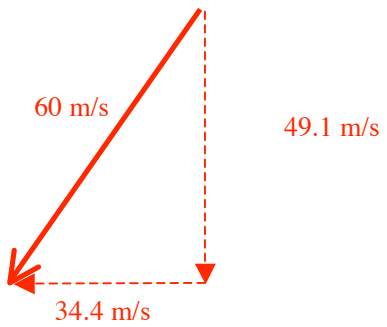

A car moves 60 m/s at an angle of 35° degrees West of South

3.

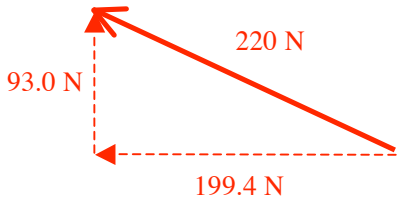

A magnet attracts a steel ball with a force of 220 Newtons at 25° North of West

4.

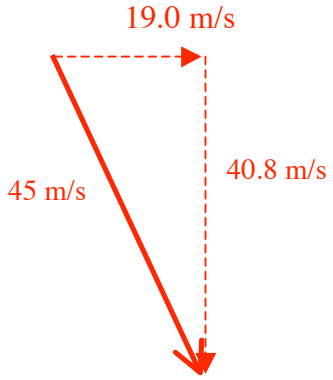

A rocket accelerates at 45 m/s^2 at 65 degrees South of East

5.

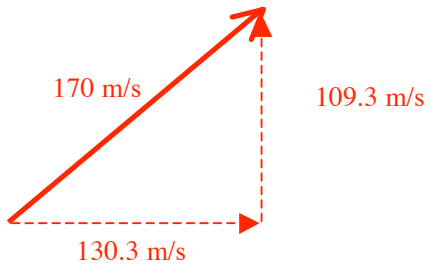

A cannonball is launched with a speed of 170 m/s at 40° above the horizontal

6.

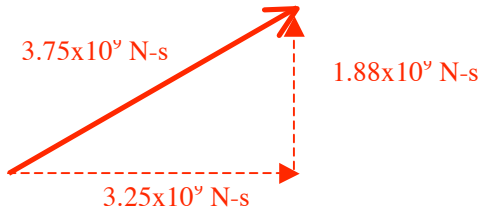

The momentum of an ocean liner is 3.75 x 10^9 N-s at 30° North of East

IV. For the next six problems, you are given two components of a vector. Calculate (after estimating) and draw the resultant of the vectors. Include direction.

1.

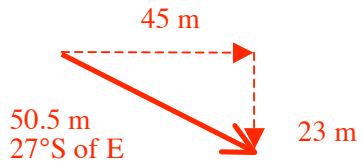

A man walks 45 meters East, then 23 meters South. What is his displacement?

2.

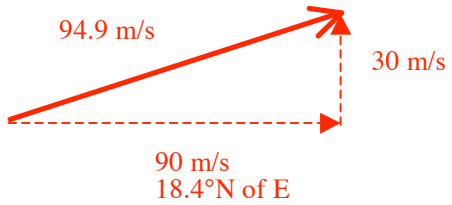

A small plane is seen moving at 90 m/s East while drifting North at a speed of 30 m/s due to high winds. What is its overall velocity?

3.

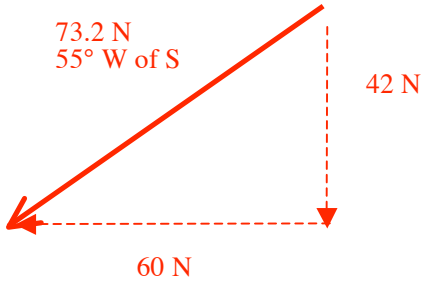

Jane pushes a box with 60 Newtons due West, while Jim pulls the same box due South with a force of 42 Newtons. What is the total force on the box?

4.

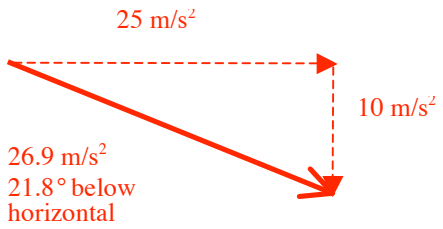

A rocket accelerates horizontally at 25 m/s^2 while at the same time gravity accelerates the rocket downward at 10 m/s^2. What is the total acceleration of the rocket?

5.

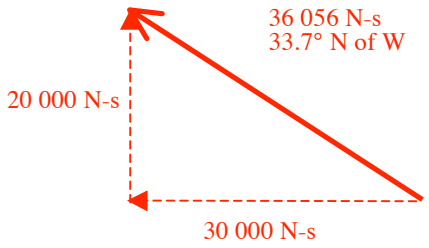

A car's momentum is 20,000 N-s North, and a truck's momentum is 30,000 N-s West. If their momenta were combined (if they collided, for example) what would the total be?

6.

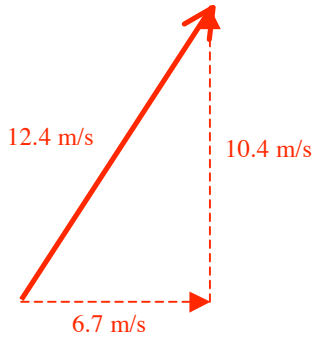

A boat sails North at 10.4 m/s (relative to the water) while a current carries it due East at 6.7 m/s. What is its velocity relative to an observer fixed on the dock?